BAHRIA COLLEGE ZAFAR CAMPUS E-8 ISLAMABAD

WORKSHEET OF MATH

MONT ADVANCE

NAME: _____ DATE: _____

The Star

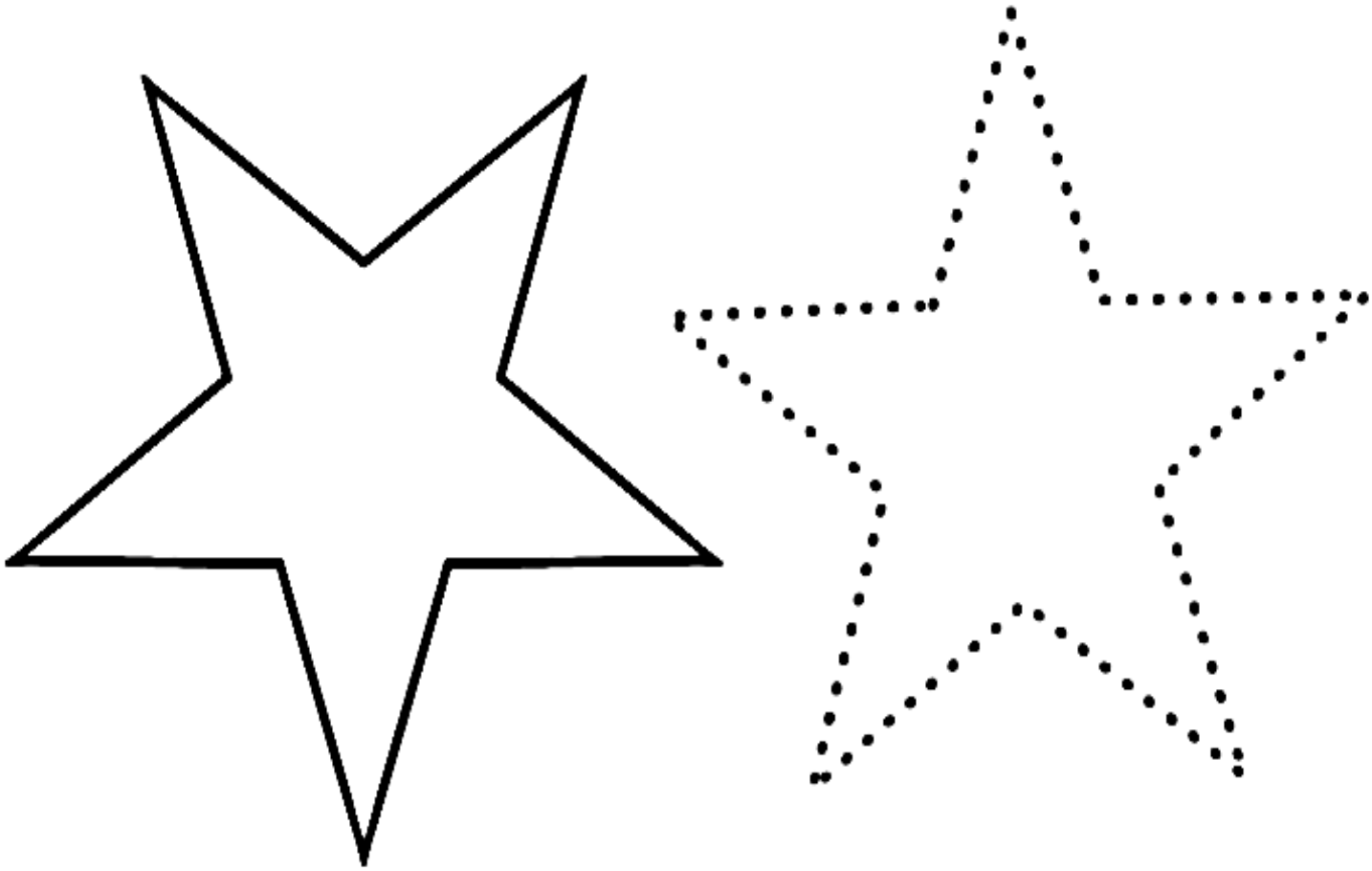

Color inside the first star, then trace the second star.

BAHRIA COLLEGE ZAFAR CAMPUS E-8 ISLAMABAD

WORKSHEET OF MATH

MONT ADVANCE

NAME: _____ DATE: _____

SQUARE

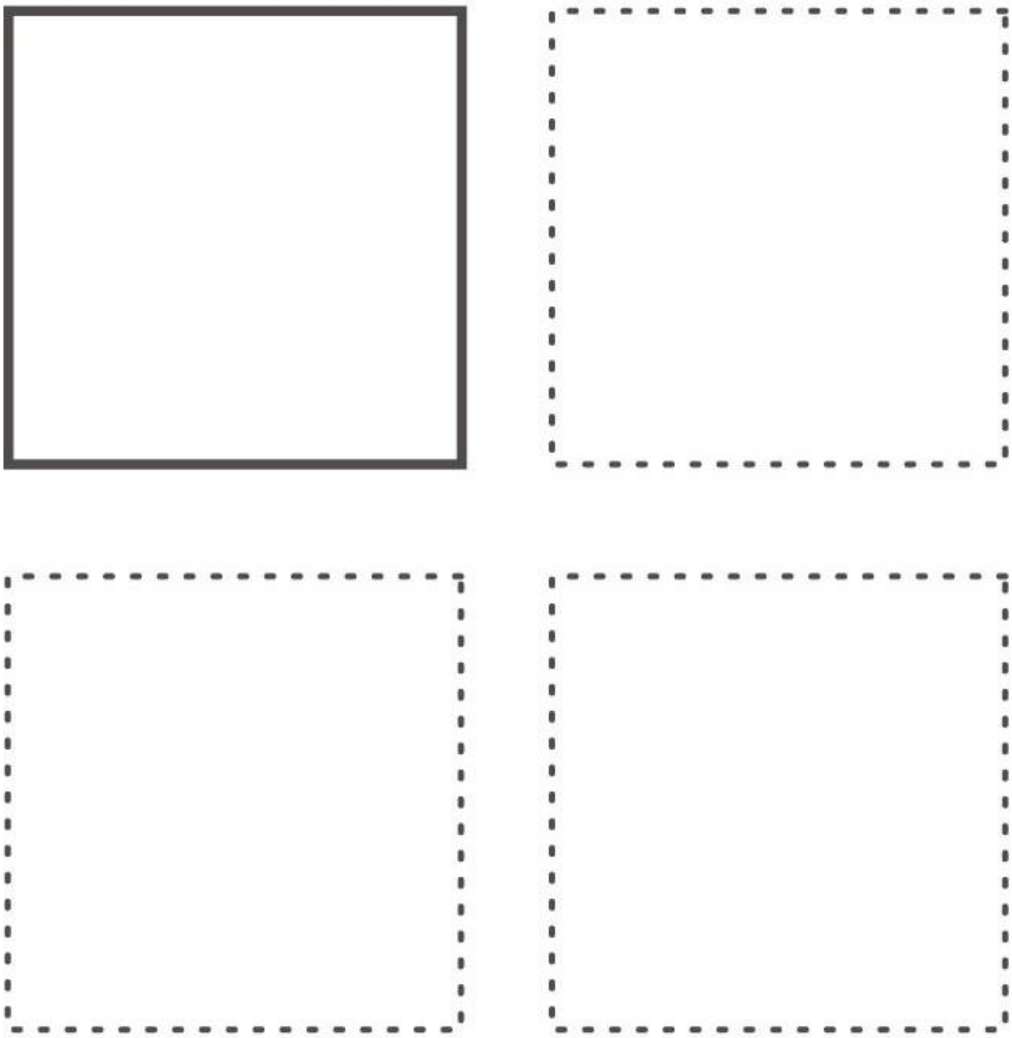

Name _____

Square

Color the first square, then trace the others.

BAHRIA COLLEGE ZAFAR CAMPUS E-8 ISLAMABAD

WORKSHEET OF MATH

MONT ADVANCE

NAME: _____ **DATE:** _____

Triangle

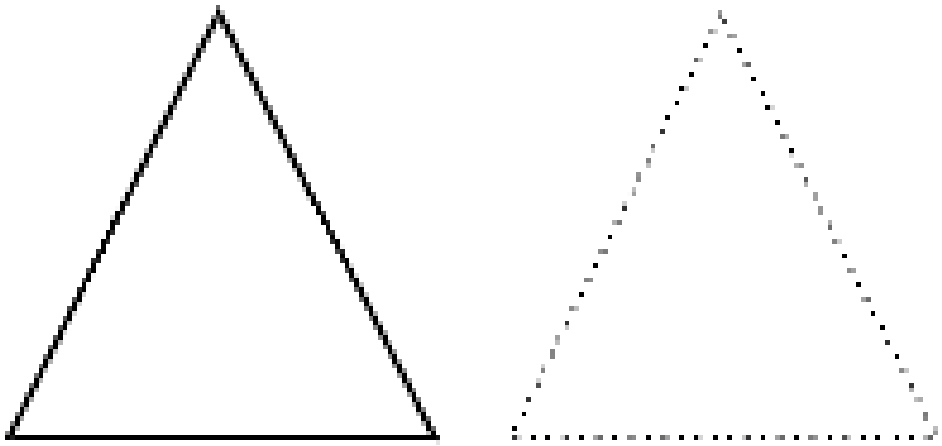

Triangle

Color inside the first triangle, then trace the second triangle.

BAHRIA COLLEGE ZAFAR CAMPUS E-8 ISLAMABAD

WORKSHEET OF MATH

MONT ADVANCE

NAME: _____ DATE: _____

Circle

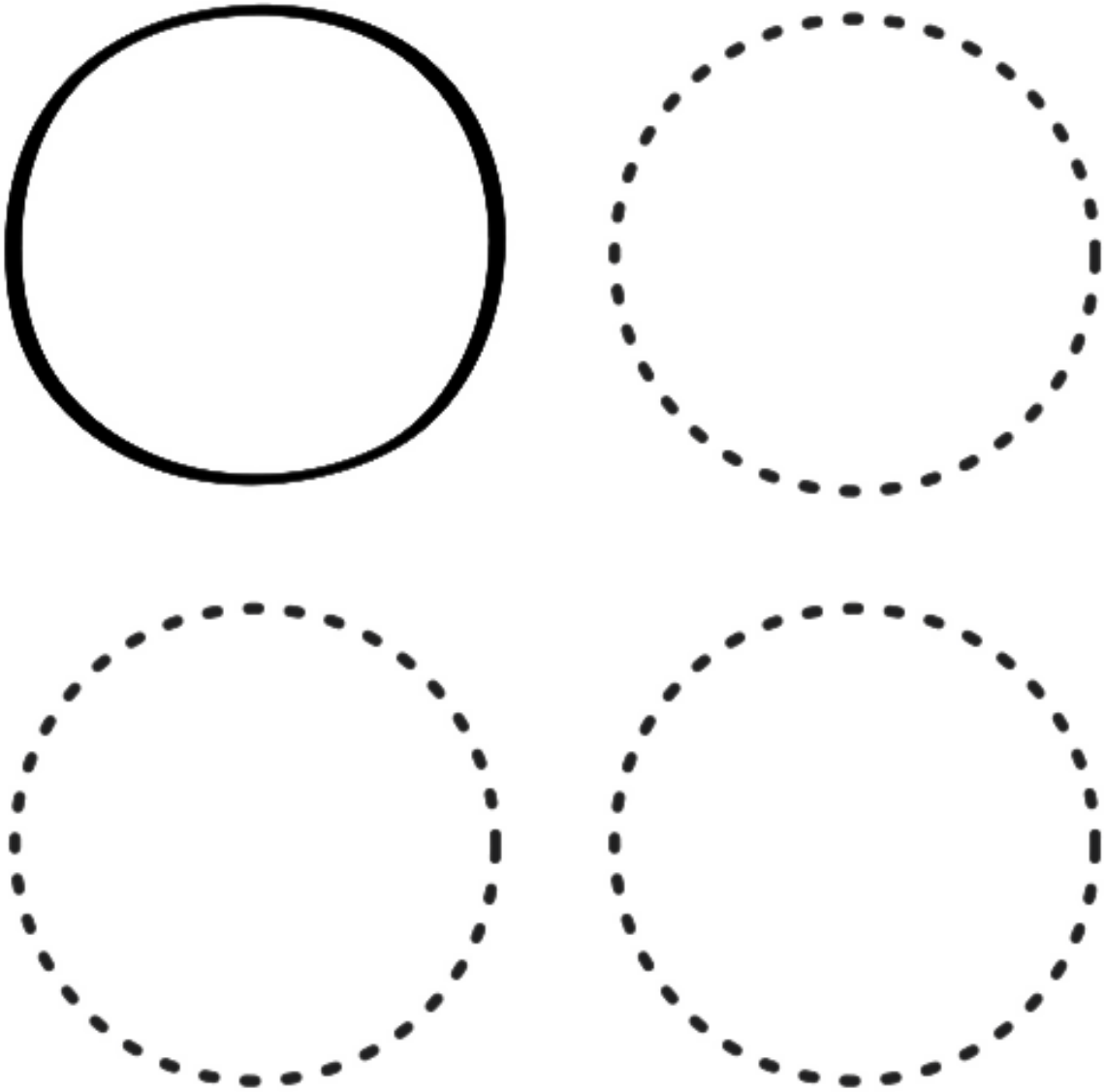

Color the first circle, then trace the others.

BAHRIA COLLEGE ZAFAR CAMPUS E-8 ISLAMABAD

WORKSHEET OF MATH

MONT ADVANCE

NAME: _____ DATE: _____

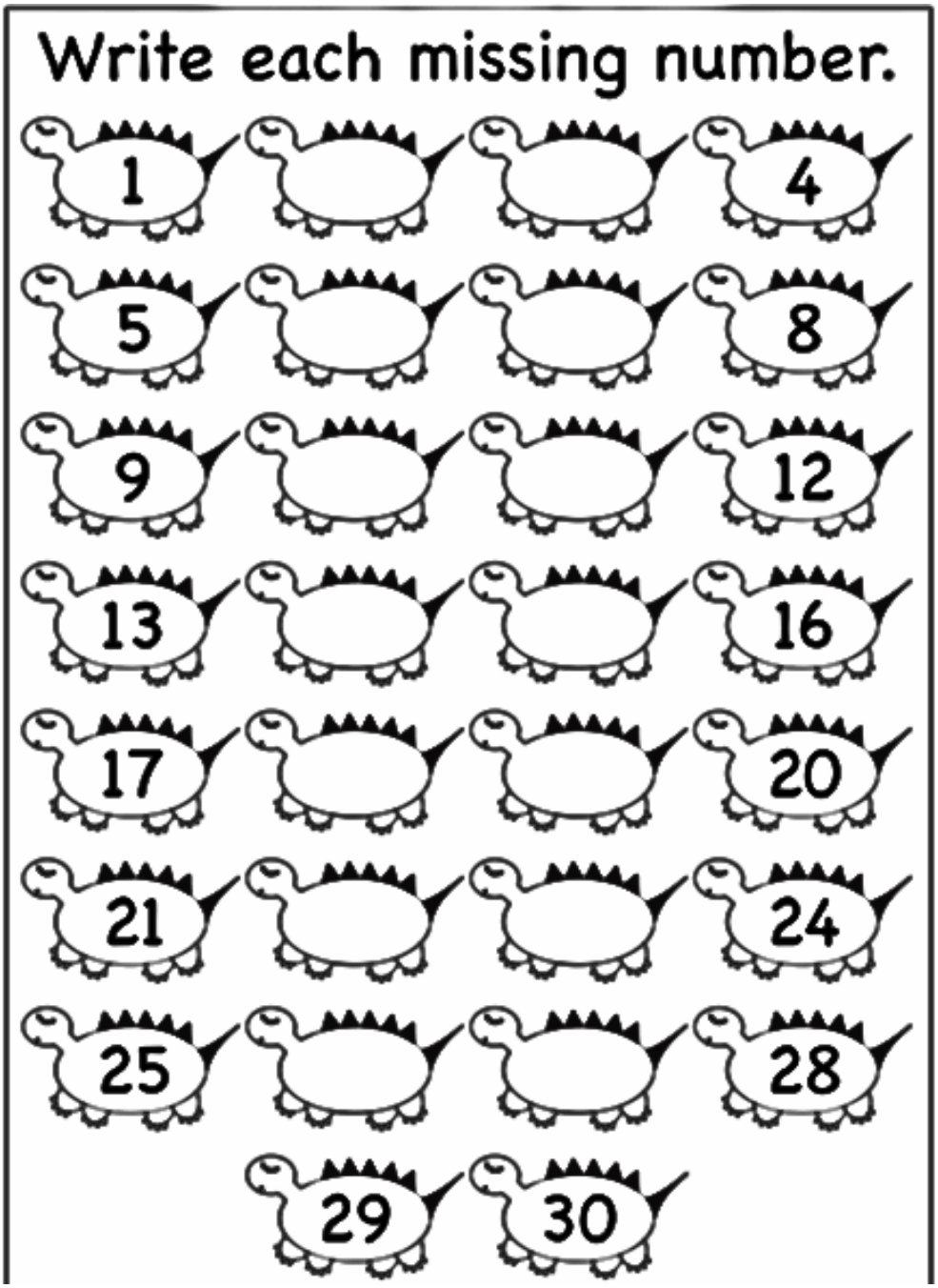

BAHRIA COLLEGE ZAFAR CAMPUS E-8 ISLAMABAD

WORKSHEET OF MATH

MONT ADVANCE

NAME: _____ DATE: _____

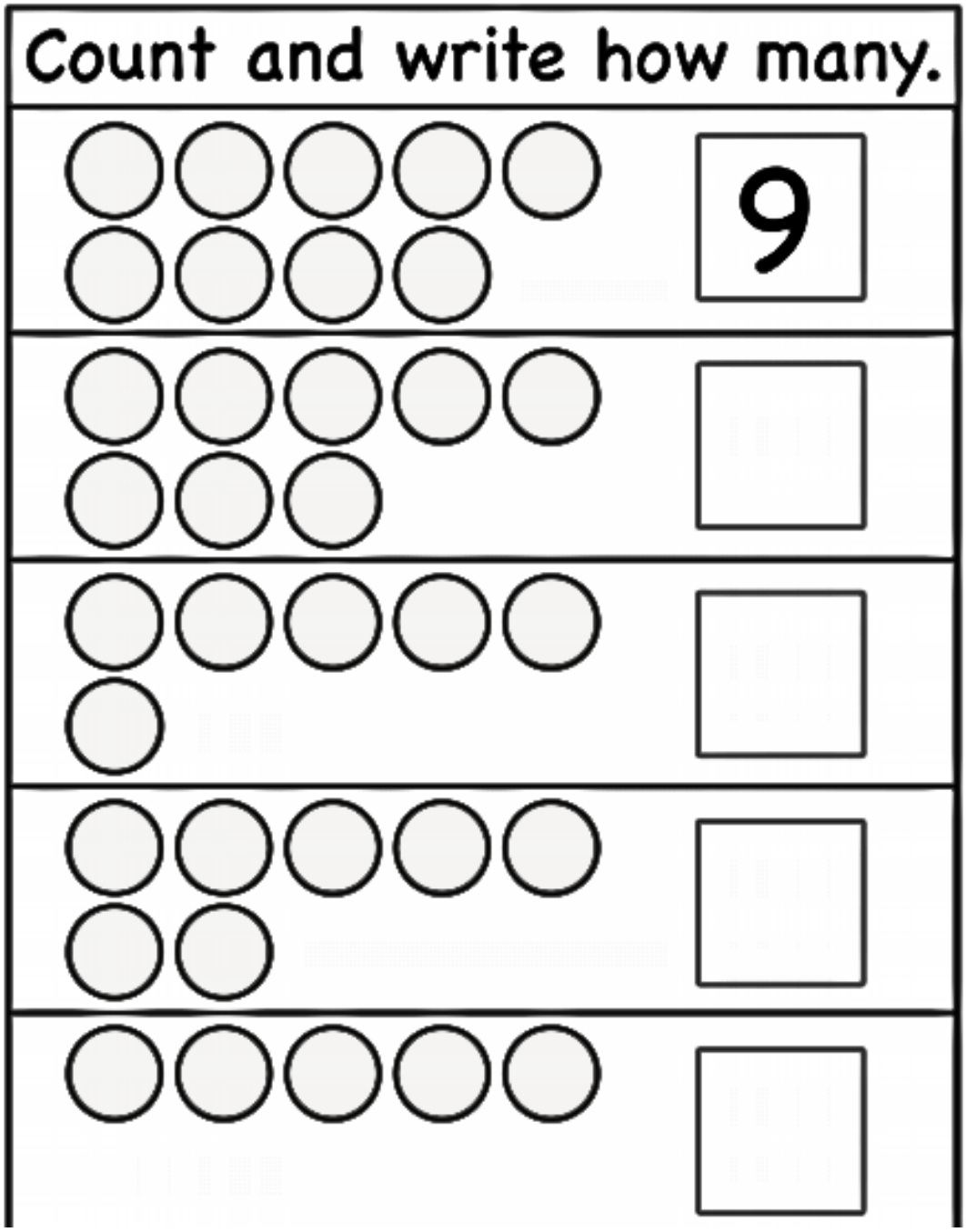

BAHRIA COLLEGE ZAFAR CAMPUS E-8 ISLAMABAD

WORKSHEET OF

MONT ADVANCE

NAME: _____ **DATE:** _____

Draw beads

1

3

5

7

9

11

13

14

15