BAHRIA COLLEGE ZAFAR CAMPUS ISLAMABAD

WORKSHEET OF 2ND TERM

SUBJECT: MATH

NAME: _____ **Class: Mont Beginner**

Class Teachers:- Ms Amber & Mrs Sumaira

Rectangle

BAHRIA COLLEGE ZAFAR CAMPUS ISLAMABAD

WORKSHEET OF 2ND TERM

SUBJECT: MATH

NAME: _____ **Class: Mont Beginner**

Class Teachers:- Ms Amber & Mrs Sumaira

Crescent

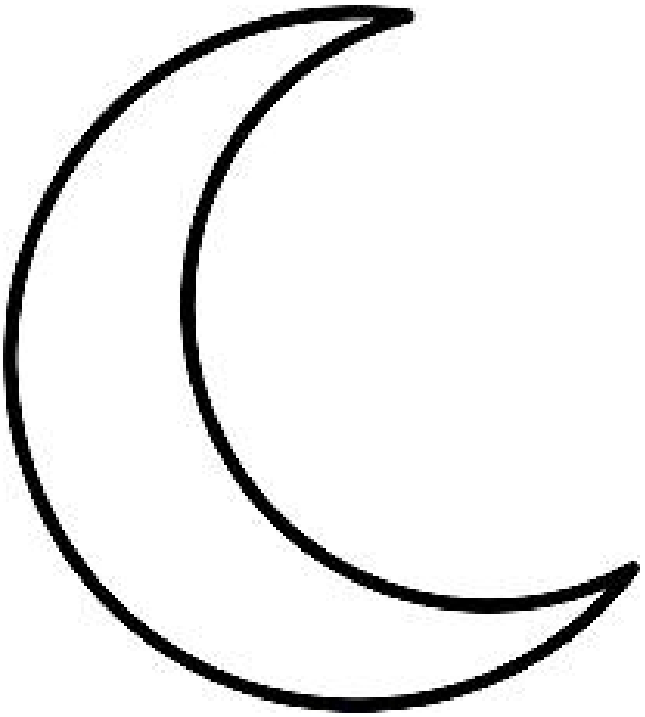

BAHRIA COLLEGE ZAFAR CAMPUS ISLAMABAD

WORKSHEET OF 2ND TERM

SUBJECT: MATH

NAME: _____ **Class: Mont Beginner**

Class Teachers:- Ms Amber & Mrs Sumaira

Oval

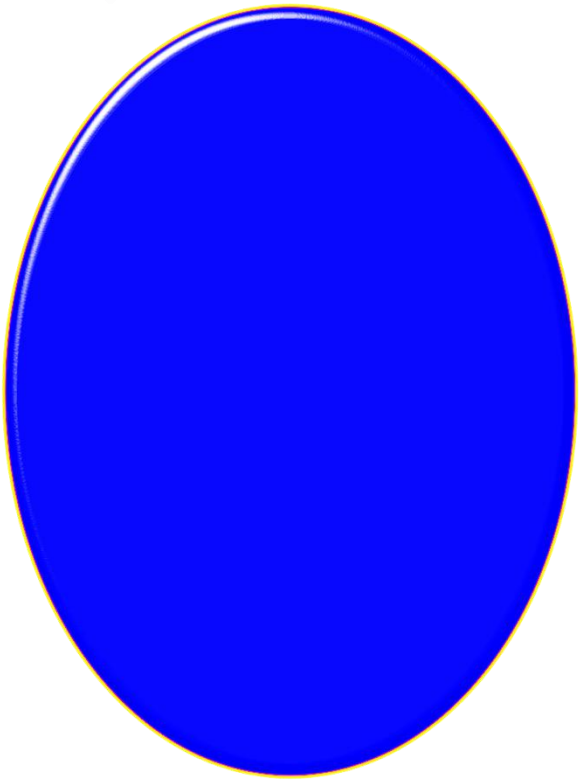

BAHRIA COLLEGE ZAFAR CAMPUS ISLAMABAD

WORKSHEET OF 2ND TERM

SUBJECT: G. KNOWLEDGE (ORAL)

NAME: _____ **Class:** Mont Beginner

Class Teachers:- Ms Amber & Mrs Sumaira

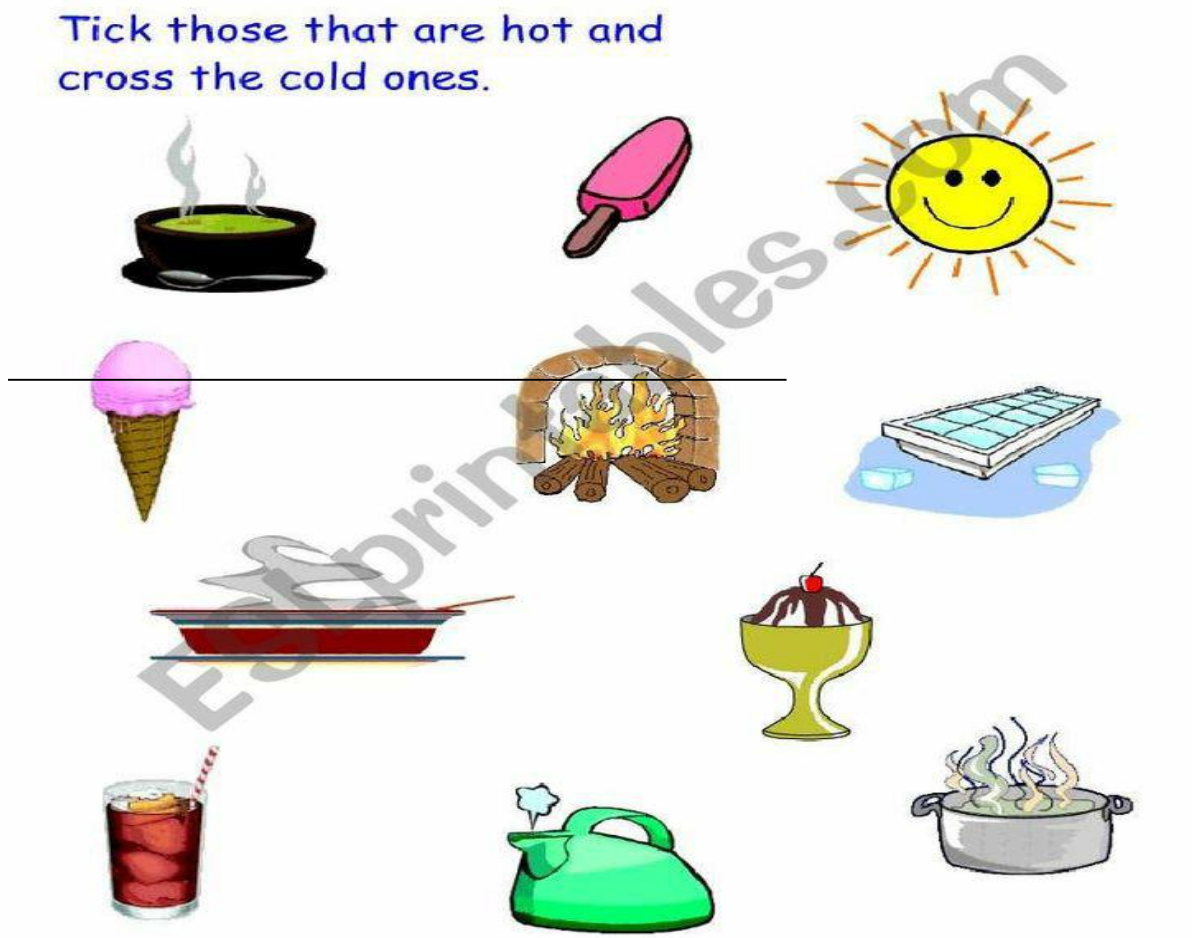

Tick those that are hot and cross the cold ones.

BAHRIA COLLEGE ZAFAR CAMPUS ISLAMABAD

WORKSHEET OF 2ND TERM

SUBJECT: G. KNOWLEDGE (ORAL)

NAME: _____ **Class:** Mont Beginner

Class Teachers:- Ms Amber & Mrs Sumaira

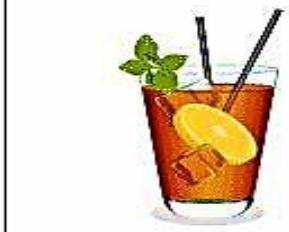

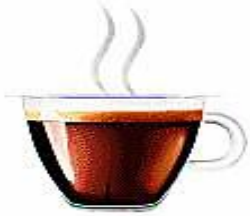

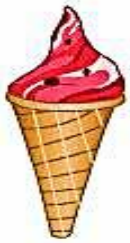

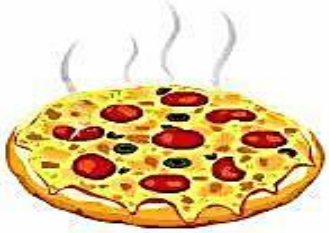

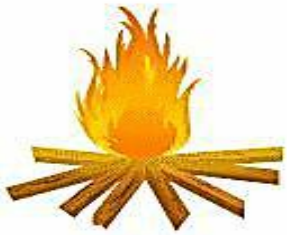

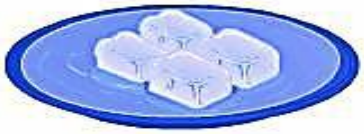

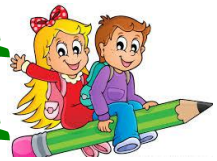

Cross the objects which are hot and tick the objects which are cold.

BAHRIA COLLEGE ZAFAR CAMPUS ISLAMABAD

WORKSHEET OF 2ND TERM

SUBJECT: G. KNOWLEDGE (ORAL)

NAME: _____ **Class: Mont Beginner**

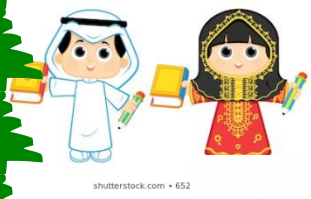

Class Teachers:- Ms Amber & Mrs Sumaira

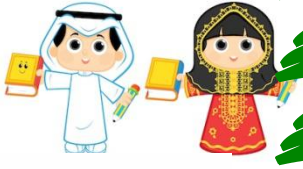

CHOOSE:

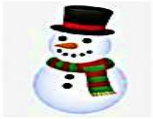 HOT COLD	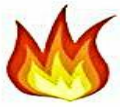 HOT COLD
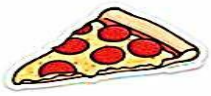 HOT COLD	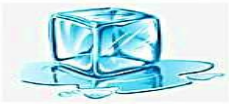 HOT COLD
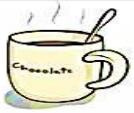 HOT COLD	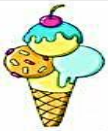 HOT COLD
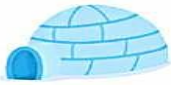 HOT COLD	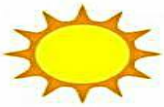 HOT COLD

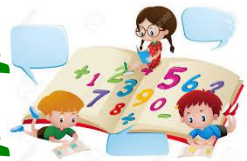

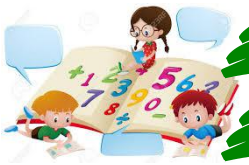

BAHRIA COLLEGE ZAFAR CAMPUS ISLAMABAD

WORKSHEET OF 2ND TERM

SUBJECT: ENGLISH

NAME: _____ **Class:** Mont Beginner

Class Teachers:- Ms Amber & Mrs Sumaira

Match the latters with the beginning sound

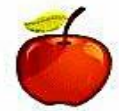
Apple

A ○ ○ b

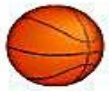
Ball

B ○ ○ d

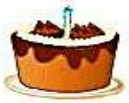
Cake

C ○ ○ e

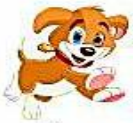
Dog

D ○ ○ a

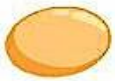
Egg

E ○ ○ f

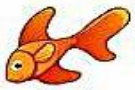
Fish

F ○ ○ c

BAHRIA COLLEGE ZAFAR CAMPUS ISLAMABA

WORKSHEET OF 2ND TERM

SUBJECT: MATH

NAME: _____ **Class:** **Mont Beginner**

Class Teachers:- Ms Amber & Mrs Sumaira

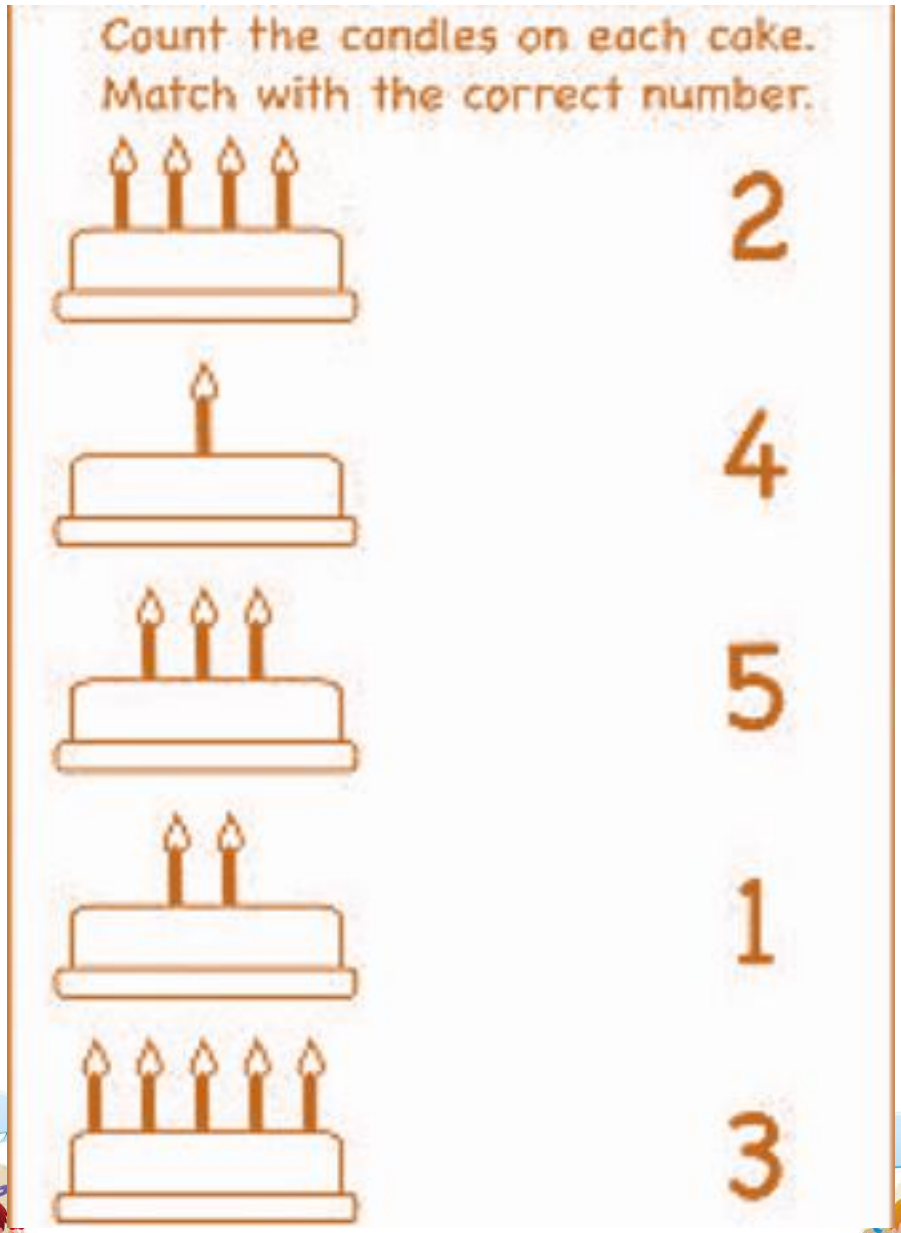

BAHRIA COLLEGE ZAFAR CAMPUS ISLAMABAD

WORKSHEET OF 2ND TERM

SUBJECT: URDU

NAME: _____ **Class:** Mont Beginner

Class Teachers:- Ms Amber & Mrs Sumaira

Match the beginning sound with the pictures

ا.	ٹ.
ب.	ث.
پ.	ت.
ت.	ا.
ٹ.	پ.
ث.	ب.

BAHRIA COLLEGE ZAFAR CAMPUS ISLAMABA

WORKSHEET OF 2ND TERM

SUBJECT: ENGLISH

NAME: _____ **Class: Mont Beginner**

Class Teachers:- Ms Amber & Mrs Sumaira

Match the beginning sound with the pictures

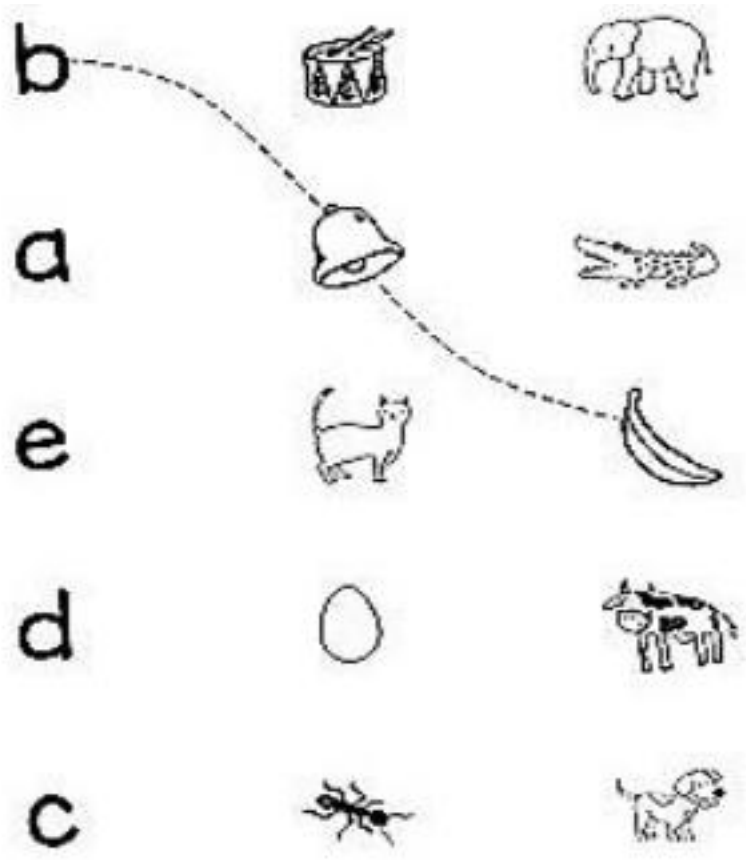

BAHRIA COLLEGE ZAFAR CAMPUS ISLAMABAD

WORKSHEET OF 2ND TERM

SUBJECT: ENGLISH

NAME: _____ **Class:** **Mont Beginner**

Class Teachers:- Ms Amber & Mrs Sumaira

Letter Picture Match

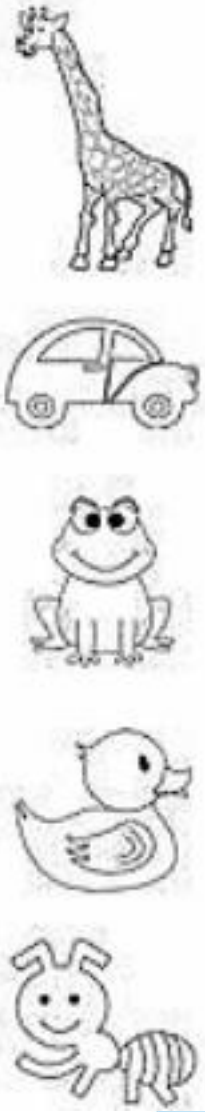

Match the words with the pictures.

C

G

A

F

D

BAHRIA COLLEGE ZAFAR CAMPUS ISLAMABAD

WORKSHEET OF 2ND TERM

SUBJECT: G. KNOWLEDGE (ORAL)

NAME: _____ **Class: Mont Beginner**

Class Teachers:- Ms Amber & Mrs Sumaira

Logical Pairing

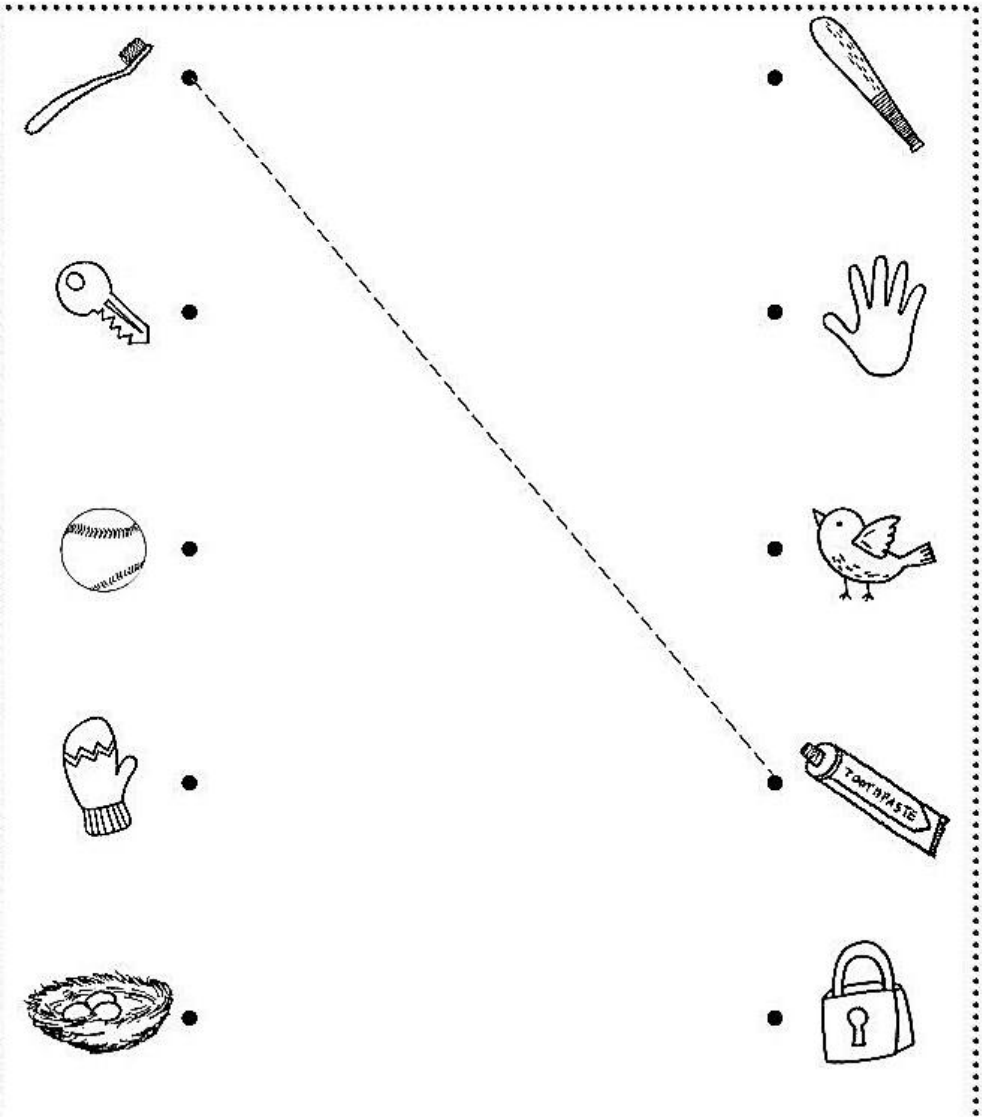

Draw a line to match items that go together.

BAHRIA COLLEGE ZAFAR CAMPUS ISLAMABAD

WORKSHEET OF 2ND TERM

SUBJECT: ENGLISH

NAME: _____ **Class:** Mont Beginner

Class Teachers:- Ms Amber & Mrs Sumaira

MATCH THE LETTERS

Match uppercase letters to lowercase letters. A → a

A	c 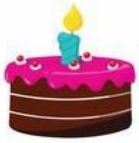
B	d 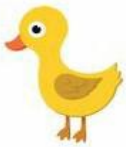
C	e
D	b 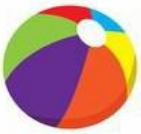
E	a 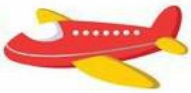

BAHRIA COLLEGE ZAFAR CAMPUS ISLAMABAD

WORKSHEET OF 2ND TERM

NAME: _____ **Class: Mont Beginner**

Class Teachers:- Ms Amber & Mrs Sumaira

Match the latters with the beginning sound

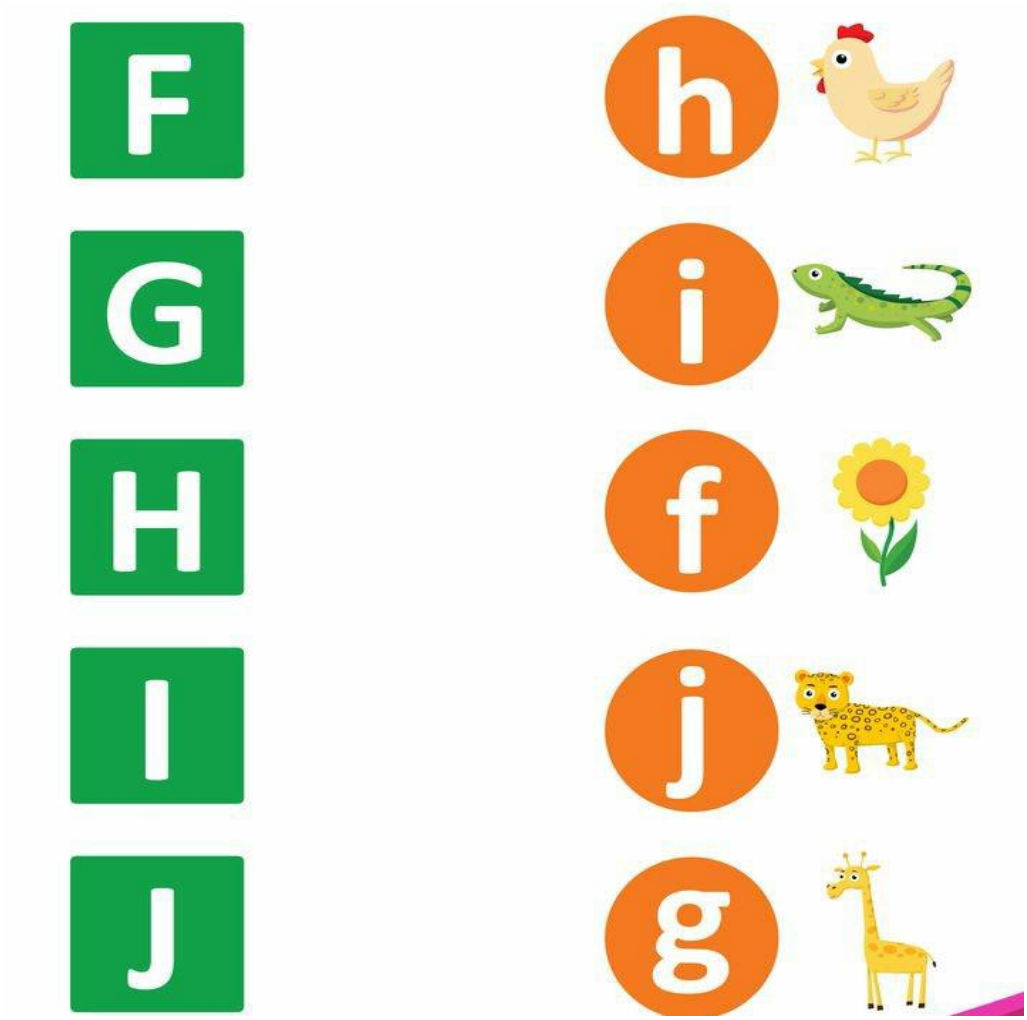

BAHRIA COLLEGE ZAFAR CAMPUS ISLAMABAD

WORKSHEET OF 2ND TERM

SUBJECT: MATH

NAME: _____ **Class:** **Mont Beginner**

Class Teachers:- Ms Amber & Mrs Sumaira

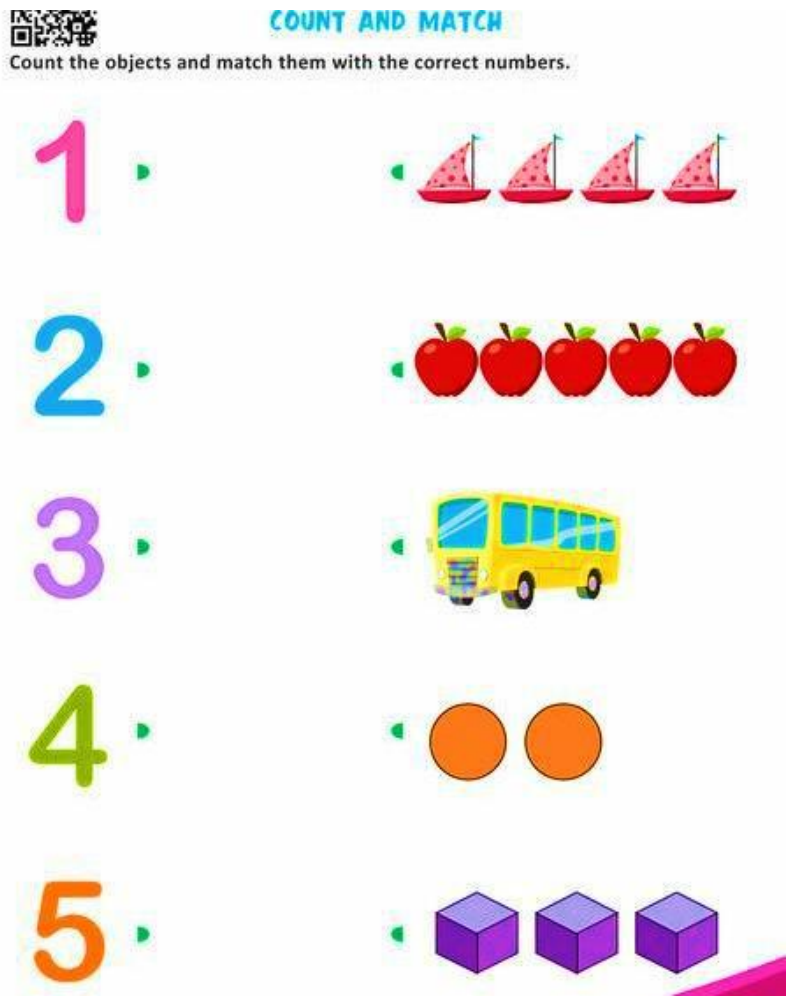

BAHRIA COLLEGE ZAFAR CAMPUS ISLAMABAD

WORKSHEET OF 2ND TERM

SUBJECT: MATH

NAME: _____ **Class:** Mont Beginner

Class Teachers:- Ms Amber & Mrs Sumaira

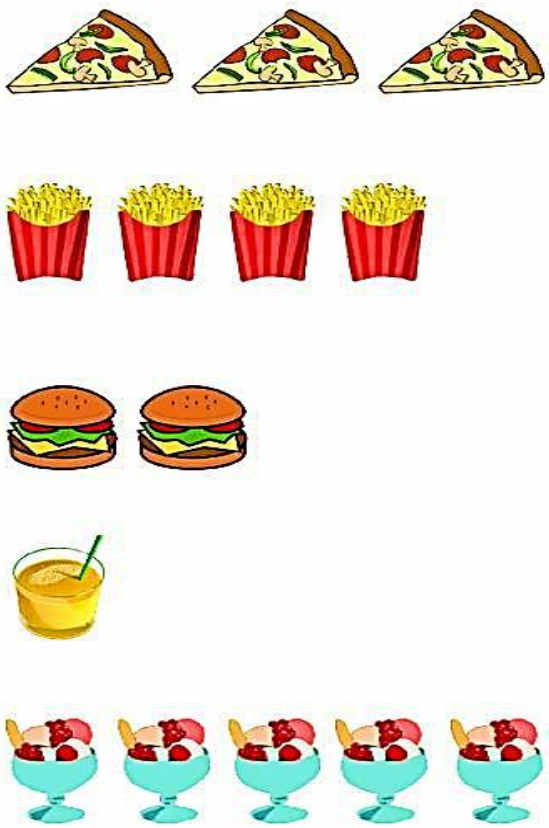

Count and match with correct number

4

3

5

1

2

BAHRIA COLLEGE ZAFAR CAMPUS ISLAMABAD

WORKSHEET OF 2ND TERM

SUBJECT: MATH

NAME: _____ **Class: Mont Beginner**

Class Teachers:- Ms Amber & Mrs Sumaira

Count and match

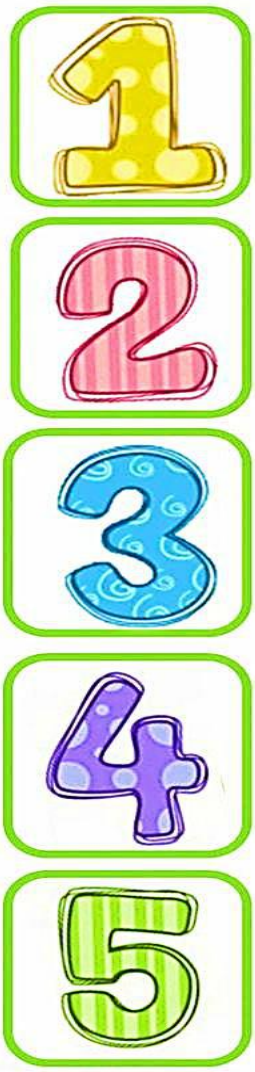

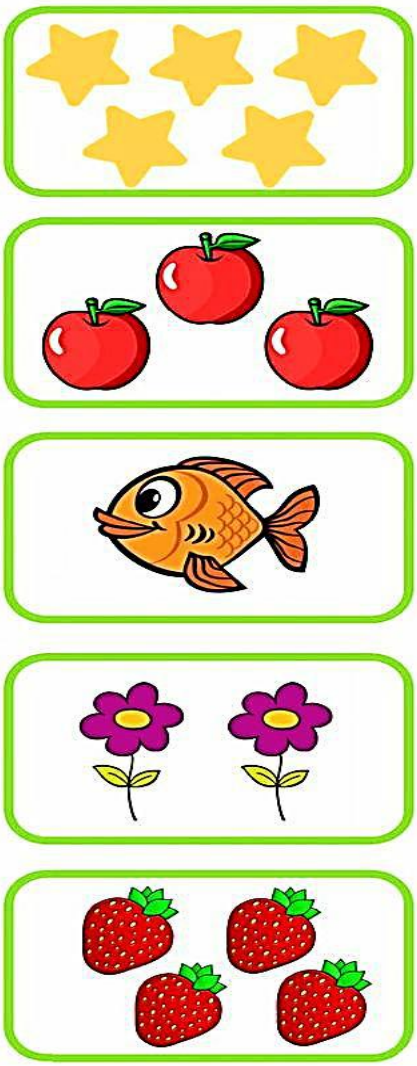

BAHRIA COLLEGE ZAFAR CAMPUS ISLAMABAD

WORKSHEET OF 2ND TERM

SUBJECT: G. KNOWLEDGE (ORAL)

NAME: _____ **Class:** Mont Beginner

Class Teachers:- Ms Amber & Mrs Sumaira

MATCH THE LAND TRANSPORTATION

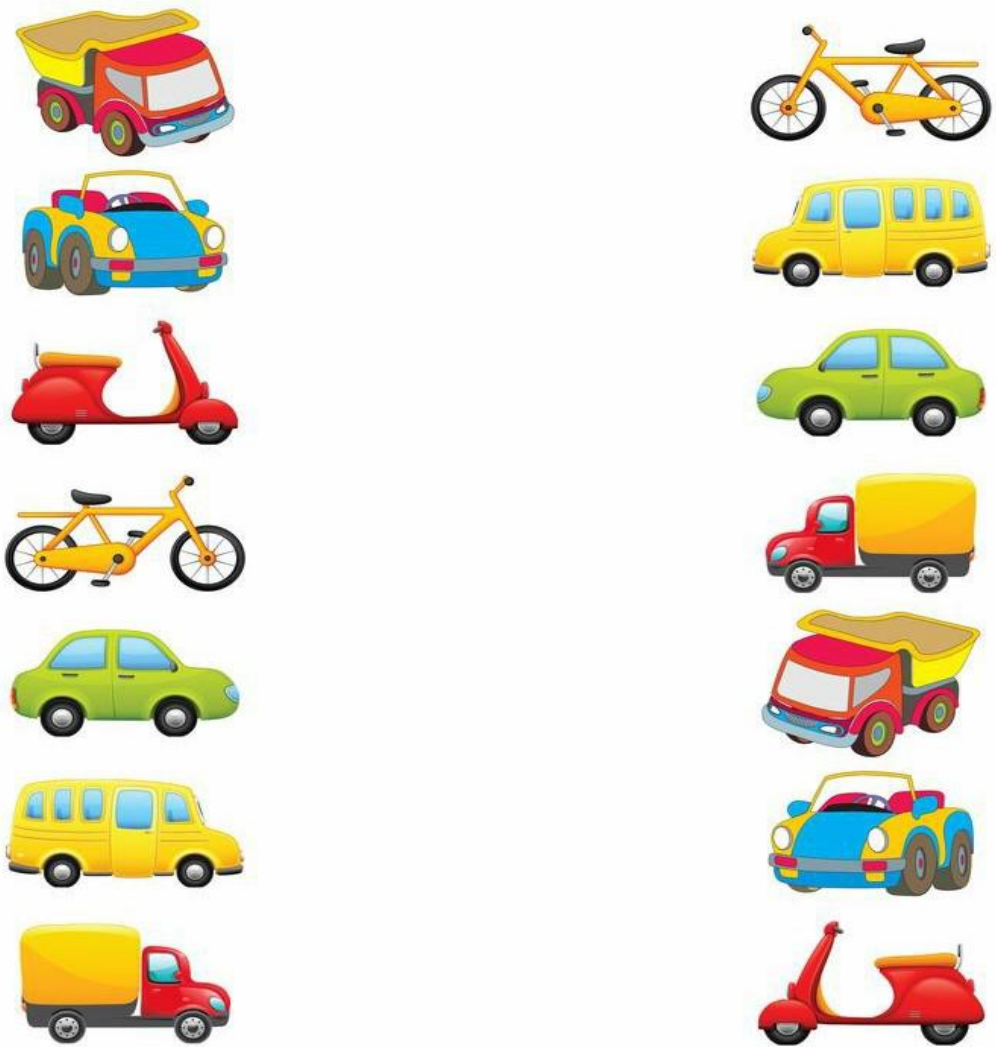

Draw a line to match similar looking land transportation.